Multi Tasking (Non-Technical) Staff Examination 2019

Roll No.	
Registration No.	
Name	SSC MTS
Test Venue	iON Digital Zone iDZ 2 Patia
Test Time	4:00 PM - 5:30 PM
Test Date	06/08/2019

Section : **General English**

Q.1 Select the most appropriate option to substitute the underlined segment in the given sentence. If there is no need to substitute it, select No Improvement.

Luckily we have got the few minutes to spare.

Ans
1. No Improvement
2. a little
3. quite few
4. a few ✔

Question ID : **239087980**
Status : **Answered**
Chosen Option : **4**

Q.2 Select the most appropriate meaning of the given idiom.

To pick up the threads

Ans
1. To examine an issue seriously
2. Being received very warmly
3. To restart from the previous closing point ✔
4. At a short distance

Question ID : **239087996**
Status : **Answered**
Chosen Option : **1**

Q.3 Find the part of the given sentence that has an error in it. If there is no error, choose 'No error'.

He has deposits all his money in banks. /No error

Ans
1. No error
2. up all his
3. He has deposits ✔
4. money in banks

Question ID : **239087978**
Status : **Answered**
Chosen Option : **3**

Q.4 Select the most appropriate synonym of the given word.

Profuse

Ans
1. Thrifty
2. Sparse
3. Aplenty ✔
4. Scarce

Question ID : **239087991**
Status : **Not Answered**
Chosen Option : **--**

Q.5 Find the part of the given sentence that has an error in it. If there is no error, choose 'No error'.

Her relatives were presented at the station to see her off. /No error

Ans
✗ 1. to see her off
✗ 2. Her relatives were
✓ 3. presented at the station
✗ 4. No error

Question ID : **239087977**
Status : **Answered**
Chosen Option : **3**

Q.6 Choose the correctly spelt word.

Ans
✓ 1. Noticeable
✗ 2. Noticable
✗ 3. Nauticable
✗ 4. Noteceable

Question ID : **239087999**
Status : **Answered**
Chosen Option : **1**

Q.7 Select the most appropriate option to fill in the blank.

Your answer book will be_____by a computer.

Ans
✓ 1. evaluated
✗ 2. submitted
✗ 3. replied
✗ 4. tested

Question ID : **2390871002**
Status : **Answered**
Chosen Option : **1**

Q.8 Select the most appropriate option to substitute the underlined segment in the given sentence. If there is no need to substitute it, select No Improvement.

Friends stand by each other <u>on time</u> of need.

Ans
✗ 1. for time
✓ 2. in times
✗ 3. No Improvement
✗ 4. of times

Question ID : **239087981**
Status : **Answered**
Chosen Option : **2**

Q.9 Select the most appropriate option to fill in the blank.

He is addicted to alcohol and exerts a bad influence_____his family.

Ans
✗ 1. for
✓ 2. on

✗ 3. about

✗ 4. in

Question ID : **239087983**
Status : **Answered**
Chosen Option : **2**

Q.10 Choose the most appropriate word that can substitute the given group of words.

Killing of pests

Ans

✗ 1. Herbicide

✗ 2. Suicide

✓ 3. Pesticide

✗ 4. Patricide

Question ID : **239087998**
Status : **Answered**
Chosen Option : **3**

Q.11 Choose the most appropriate word that can substitute the given group of words.

A group of ships

Ans

✓ 1. Fleet

✗ 2. Bevy

✗ 3. Suite

✗ 4. Army

Question ID : **239087997**
Status : **Answered**
Chosen Option : **1**

Q.12 Select the most appropriate antonym of the given word.

Relaxed

Ans

✗ 1. Calm

✗ 2. Arrogant

✗ 3. Peaceful

✓ 4. Tense

Question ID : **239087993**
Status : **Answered**
Chosen Option : **4**

Q.13 Select the most appropriate option to substitute the underlined segment in the given sentence. If there is no need to substitute it, select No Improvement.

In his coming film the Spider-Man <u>will be seen</u> in European cities.

Ans

✗ 1. was seen

✓ 2. No Improvement

✗ 3. has seen

✗ 4. had been seen

Question ID : **239087982**
Status : **Answered**
Chosen Option : **2**

Q.14 Select the most appropriate meaning of the given idiom.

sail in the same boat

Ans
1. pay a very low price forsomething
2. be in the same situation asothers
3. be in heavy debt
4. go for a boat ride

Question ID : **239087995**
Status : **Answered**
Chosen Option : **2**

Q.15 Choose the correctly spelt word.

Ans
1. Pasenger
2. Passinger
3. Passengger
4. Passenger

Question ID : **2390871000**
Status : **Answered**
Chosen Option : **4**

Q.16 Find the part of the given sentence that has an error in it. If there is no error, choose 'No error'.

He went up to her and asks her why she had insulted him. /No error

Ans
1. He went up to her
2. No error
3. she had insulted him
4. and asks her why

Question ID : **239087979**
Status : **Answered**
Chosen Option : **4**

Q.17 Select the most appropriate option to fill in the blank.

Raja_____the house before Hari got there.

Ans
1. left
2. had left
3. will leave
4. leaves

Question ID : **239087984**
Status : **Answered**
Chosen Option : **2**

Q.18 Select the most appropriate synonym of the given word.

Rectify

Ans
1. Raid
2. Bend
3. Folly
4. Amend

Question ID : **239087992**
Status : **Answered**
Chosen Option : **4**

Q.19 Select the most appropriate option to fill in the blank.

The teacher was very_____in his subject.

Ans
1. top
2. master
3. proficient
4. best

Question ID : **2390871001**
Status : **Answered**
Chosen Option : **3**

Q.20 Select the most appropriate antonym of the given word.

Steep

Ans
1. Flat
2. Shallow
3. Rough
4. Narrow

Question ID : **239087994**
Status : **Answered**
Chosen Option : **3**

Comprehension:

In the following passage some words have been deleted. Fill in the blanks with the help of the alternatives given. Select the most appropriate option for each blank.

The Thane Municipal Transport (TMT) has seen a 6% drop (1)_____passenger density after the Brihanmumbai Electric Supply and Transport (BEST) reduced (2)_____bus fares recently. The drop, though small is enough to setthe (3)_____bells ringing. TMT plies nearly 300 buses and is already facing (4)_____in managing regular schedules. The ticket cost cut by BEST (5)_____TMT routes that overlap that of the BEST.

SubQuestion No : 21

Q.21 Select the most appropriate option for blank No. 1.

Ans
1. in
2. of
3. on
4. from

Question ID : **239087986**
Status : **Answered**
Chosen Option : **1**

Comprehension:

In the following passage some words have been deleted. Fill in the blanks with the help of the alternatives given. Select the most appropriate option for each blank.

The Thane Municipal Transport (TMT) has seen a 6% drop (1)_____passenger density after the Brihanmumbai Electric Supply and Transport (BEST) reduced (2)_____bus fares recently. The drop, though small is enough to setthe (3)_____bells ringing. TMT plies nearly 300 buses and is already facing (4)_____in managing regular schedules. The ticket cost cut by BEST (5)_____TMT routes that overlap that of the BEST.

SubQuestion No : 22

Q.22 Select the most appropriate option for blank No. 2.

Ans
1. his
2. its
3. it's
4. her

Question ID : **239087987**
Status : **Answered**
Chosen Option : **2**

Comprehension:

In the following passage some words have been deleted. Fill in the blanks with the help of the alternatives given. Select the most appropriate option for each blank.

The Thane Municipal Transport (TMT) has seen a 6% drop (1)_____passenger density after the Brihanmumbai Electric Supply and Transport (BEST) reduced (2)_____bus fares recently. The drop, though small is enough to setthe (3)_____bells ringing. TMT plies nearly 300 buses and is already facing (4)_____in managing regular schedules. The ticket cost cut by BEST (5)_____TMT routes that overlap that of the BEST.

SubQuestion No : 23

Q.23 Select the most appropriate option for blank No. 3.

Ans
✗ 1. clock-tower
✓ 2. alarm
✗ 3. church
✗ 4. temple

Question ID : **239087988**
Status : **Answered**
Chosen Option : **2**

Comprehension:

In the following passage some words have been deleted. Fill in the blanks with the help of the alternatives given. Select the most appropriate option for each blank.

The Thane Municipal Transport (TMT) has seen a 6% drop (1)_____passenger density after the Brihanmumbai Electric Supply and Transport (BEST) reduced (2)_____bus fares recently. The drop, though small is enough to setthe (3)_____bells ringing. TMT plies nearly 300 buses and is already facing (4)_____in managing regular schedules. The ticket cost cut by BEST (5)_____TMT routes that overlap that of the BEST.

SubQuestion No : 24

Q.24 Select the most appropriate option for blank No. 4.

Ans
✓ 1. difficulties
✗ 2. consequences
✗ 3. facilities
✗ 4. differences

Question ID : **239087989**
Status : **Answered**
Chosen Option : **1**

Comprehension:

In the following passage some words have been deleted. Fill in the blanks with the help of the alternatives given. Select the most appropriate option for each blank.

The Thane Municipal Transport (TMT) has seen a 6% drop (1)_____passenger density after the Brihanmumbai Electric Supply and Transport (BEST) reduced (2)_____bus fares recently. The drop, though small is enough to setthe (3)_____bells ringing. TMT plies nearly 300 buses and is already facing (4)_____in managing regular schedules. The ticket cost cut by BEST (5)_____TMT routes that overlap that of the BEST.

SubQuestion No : 25

Q.25 Select the most appropriate option for blank No. 5.

Ans
✗ 1. has impacting
✗ 2. impacting
✗ 3. impact
✓ 4. has impacted

Question ID : **239087990**

Status : **Answered**
Chosen Option : **4**

Section : **General Intelligence & Reasoning**

Q.1 By interchanging which two signs the equation will be correct?

6 + 9 × 2 – 3 ÷ 4 = 8

Ans
✔ 1. – and ÷
✘ 2. – and +
✘ 3. + and ÷
✘ 4. ÷ and ×

Question ID : **239087742**
Status : **Answered**
Chosen Option : **1**

Q.2 Select the option that is related to the third number in the same way as the second number is related to the first number.

16 : 9 :: 36 : ?

Ans
✘ 1. 17
✔ 2. 19
✘ 3. 23
✘ 4. 11

Question ID : **239087739**
Status : **Answered**
Chosen Option : **2**

In the following question below are given some statements followed by some conclusions based on those statements. Taking the given statements to be true even if they seem to be at variance from commonly known facts. Read all the conclusions and then decide which of the given conclusion logically follows the given statements.

Statements:
I. No T is L.
II. All L are K.

Conclusions:
I. Some K are L.
II. Some K are T.
III. No K is L.

Ans
✘ 1. Both conclusion II and III follows
✘ 2. Neither conclusion follow
✘ 3. Only conclusion II follows
✔ 4. Only conclusion I follows

Question ID : **239087736**
Status : **Answered**
Chosen Option : **4**

Q.4 Five boys J, K, L, M and T are standing in a queue one after the other (not necessarily in the same order). There is only one boy between K and J. There is only one boy between K and L. There are four boys behind J. T is three places ahead of L. How many boys are ahead of M?

Ans
✔ 1. 3
✘ 2. 0
✘ 3. 2
✘ 4. 1

Question ID : **239087734**
Status : **Answered**
Chosen Option : **1**

Q.5 By interchanging which two numbers, the val ue obtained after solving the given equation will be '13'?

7 + 8 ÷ 4 × 3

Ans
✔ 1. 8 and 3
✘ 2. 8 and 4
✘ 3. 7 and 3
✘ 4. 3 and 4

Question ID : **239087741**
Status : **Answered**
Chosen Option : **1**

Q.6 Six cameras G, H, P, S, K and I are placed in a row facing towards north (Not necessarily in the same order). S is placed second to the left of I. H is placed second to the right of G. K is placed third to the left of G.
Which of the following statement is correct about camera I?

Ans
✘ 1. I is not the immediate neighbour of H
✘ 2. I is between G and S
✔ 3. P is third to left of I
✘ 4. I is to the immediate left of G

Question ID : **239087732**
Status : **Answered**
Chosen Option : **3**

Q.7

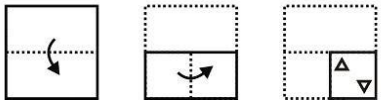

A piece of paper is folded and punched as shown below in the question figures. From the given answer figures, indicate how it will appear when opened?

Ans

✘ 1.
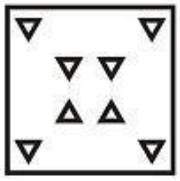

✘ 2.
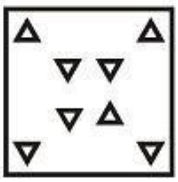

✘ 3.
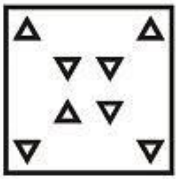

✔ 4.
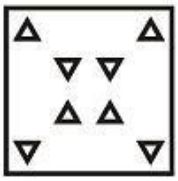

Question ID : **239087747**
Status : **Answered**
Chosen Option : **4**

Q.8 In the following question, select the number which can be placed at the sign of question mark (?) from the given alternatives.

5	1	3
9	9	4
6	?	7
29	22	18

Ans

✗ 1. 5

✓ 2. 3

✗ 3. 6

✗ 4. 4

Question ID : **239087740**
Status : **Answered**
Chosen Option : **2**

Q.9

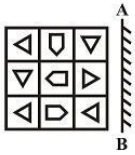

If a mirror is placed on the line AB, then which of the answer figures is the right image of the given figure?

Ans

✗ 1. 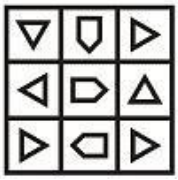

✓ 2. 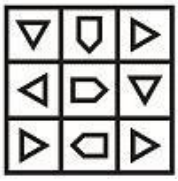

✗ 3. 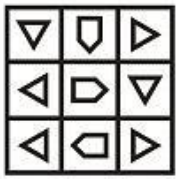

✗ 4. 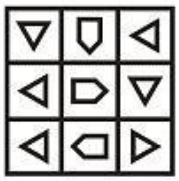

Question ID : **239087746**
Status : **Answered**
Chosen Option : **2**

Q.10 Identify the diagram that best represents the relationship among the given classes.

Pentagon, Hexagon, Figure

Ans

✔ 1. 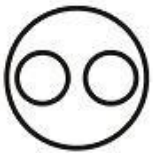

✘ 2. 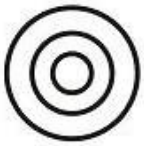

✘ 3. 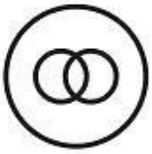

✘ 4. 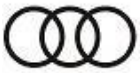

Question ID : **239087748**
Status : **Answered**
Chosen Option : **1**

Q.11 In the following question below are given some statements followed by some conclusions based on those statements. Taking the given statements to be true even if they seem to be at variance from commonly known facts. Read all the conclusions and then decide which of the given conclusion logically follows the given statements.

Statements:
I. Some numbers are letters.
II. No letter is water.

Conclusions:
I. Some water are numbers.
II. Some letters are number.
III. All letters are water.

Ans
✘ 1. Both conclusion I and III follows
✘ 2. Only conclusion I follows
✔ 3. Only conclusion II follows
✘ 4. Neither conclusion follow

Question ID : **239087735**
Status : **Answered**
Chosen Option : **3**

Q.12 In a certain code language, 'JAN' is written as '25', 'WED' is written as '32'. What is the code for 'SEP' in that code language?

Ans
✘ 1. 38
✘ 2. 39
✔ 3. 40
✘ 4. 41

Question ID : **239087730**
Status : **Answered**
Chosen Option : **3**

Q.13 A series is given with one term missing. Select the correct alternative from the given ones that will complete the series.

LP, MR, ? , OV, PX

Ans
✘ 1. MT
✘ 2. NU

✗ 3. MU

✓ 4. NT

Question ID : **239087724**
Status : **Answered**
Chosen Option : **4**

Q.14

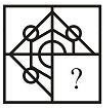

Study the given pattern carefully and select the figure that will complete the pattern given in the question figure.

Ans

✗ 1. 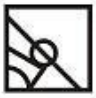

✗ 2. 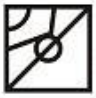

✗ 3. 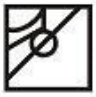

✓ 4. 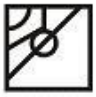

Question ID : **239087744**
Status : **Answered**
Chosen Option : **4**

Q.15 In a certain code language, 'DRAUGH' is written as 'LKYEVH'. What is the code for 'MAHTOS' in that code language?

Ans

✗ 1. WSXLFQ

✗ 2. XTYMER

✓ 3. WSXLEQ

✗ 4. XTYMFR

Question ID : **239087728**
Status : **Answered**
Chosen Option : **3**

Q.16 Select the option that is related to the third term in the same way as the second term is related to the first term.

Rainbow : Sky : : Tsunami : ?

Ans

✗ 1. Pond

✓ 2. Sea

✗ 3. Land

✗ 4. Atmosphere

Question ID : **239087726**
Status : **Answered**
Chosen Option : **2**

Q.17 Select the number that can replace the question mark (?) in the following series.

12, 12, 24, 72, 288, ?

Ans

1. 1228

✔ 2. 1440

✘ 3. 1680

✘ 4. 1448

Question ID : **239087738**
Status : **Answered**
Chosen Option : **2**

Q.18 In a certain code language, 'MOTHER' is written as 'TOMREH'. What is the code for 'STORME' in that code language?

Ans

✘ 1. OUSEMR

✘ 2. EMROTS

✘ 3. MROTES

✔ 4. OTSEMR

Question ID : **239087729**
Status : **Answered**
Chosen Option : **4**

Q.19

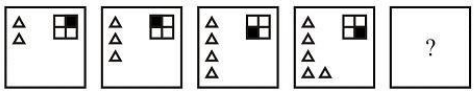

In the following question, select the figure which can be placed at the sign of question mark (?) from the given alternatives.

Ans

✘ 1. 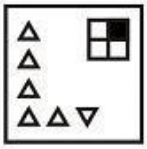

✘ 2. 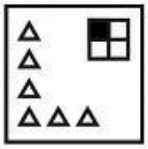

✔ 3. 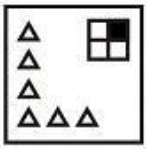

✘ 4. 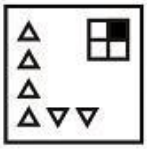

Question ID : **239087743**
Status : **Answered**
Chosen Option : **3**

Q.20 In a certain code language, 'ROCKS' is written as '82649', 'MENTR' is written as '01578'. What is the code for 'TROMN' in that code language?

Ans

✔ 1. 78205

✘ 2. 78203

✘ 3. 76205

✘ 4. 70581

Question ID : **239087731**
Status : **Answered**

Chosen Option : **1**

Q.21

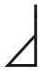

From the given answer figures, select the one in which the question figure is hidden/embedded. (Rotation not allowed)

Ans

✗ 1.

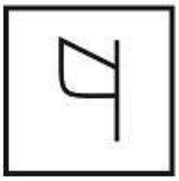

✗ 2.

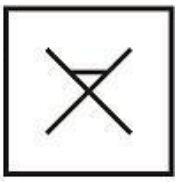

✓ 3.

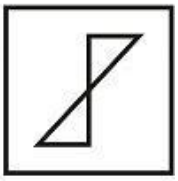

✗ 4.

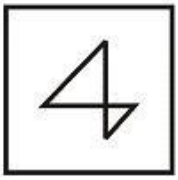

Question ID : **239087745**
Status : **Answered**
Chosen Option : **3**

Q.22 Select the number that can replace the question mark (?) in the following series.

16, 49, 149, 450, 1354, ?

Ans

✓ 1. 4067

✗ 2. 4062

✗ 3. 4066

✗ 4. 4068

Question ID : **239087737**
Status : **Answered**
Chosen Option : **1**

Q.23 In the following question, select the related letters from the given alternatives.

JRM : DLG :: TNL : ?

Ans

✓ 1. NHF

✗ 2. NHE

✗ 3. MHF

✗ 4. MHE

Question ID : **239087727**
Status : **Answered**
Chosen Option : **1**

Q.24 ✓ 35 years **उस ि व न कर" जो दूसरे श से उसी तरह से संबंधित है जैसे दूसरा श पहले श से**

संबंधित है।

पकडना : चिमटा :: खोदना : ?

Ans
1. कलम
2. गटर
3. चम्च
4. कुदाल ✔

Question ID : **239087725**
Status : **Answered**
Chosen Option : **4**

Q.25 Six players C, E, G, I, K and M are standing in a row facing towards north (Not necessarily in the same order). Two players are standing between C and M. I is standing to the immediate left of C. E is standing second to the left of G. K is third to the right of G.
Who is standing second to the right of I?

Ans
1. E
2. M
3. K ✔
4. C

Question ID : **239087733**
Status : **Answered**
Chosen Option : **3**

Q.1 If X : Y = 13 : 12 and X – Y = 2, then what is value of 2X + 3Y?

Ans
1. 144
2. 120
3. 124 ✔
4. 136

Question ID : **239087860**
Status : **Answered**
Chosen Option : **3**

Q.2 The radii of a right circular cone and a right circular cylinder are in the ratio 2 : 3. If the ratio of the heights of the cone and the cylinder is 3 : 4, then what is the ratio of the volumes of the cone and the cylinder?

Ans
1. 1 : 6
2. 1 : 3
3. 1 : 9 ✔
4. 2 : 3

Question ID : **239087868**
Status : **Answered**
Chosen Option : **2**

Q.3 Average age of 9 men is 45 years. If age of one woman is included, then the average age becomes 44 years. What is the age of the woman?

Ans
1. 44 years
2. 30 years
3. 40 years
4.

Question ID : **239087853**
Status : **Answered**
Chosen Option : **4**

Q.4 P sold an article to Q at a profit of 20%. Q sold the same article to R at a loss of 25%. R sold the same article to T at a profit of 50%. If P bought the article at ₹100, then at what price did T buy that article?

Ans
✗ 1. ₹145
✗ 2. ₹125
✗ 3. ₹115
✓ 4. ₹135

Question ID : **239087858**
Status : **Answered**
Chosen Option : **4**

Q.5 What is the value of $(6 \; of \; 4 \div 16 \times 48) \div 8 \times 4 + 2 \times 3 \div 6 + 5\,(6-2)$?

Ans
✗ 1. 63
✗ 2. 79
✗ 3. 67
✓ 4. 57

Question ID : **239087851**
Status : **Answered**
Chosen Option : **4**

Q.6 ₹480 is invested at simple interest. It becomes ₹520 after 20 months. What is the interest rate per annum?

Ans
✗ 1. 6%
✓ 2. 5%
✗ 3. 8%
✗ 4. 4%

Question ID : **239087862**
Status : **Answered**
Chosen Option : **2**

Q.7 The monthly incomes of A and B are ₹12000 and ₹15000 respectively. The monthly expenditure of A is ₹8000. If the ratio of the monthly expenditures of A and B is 2 : 3, then what is the sum of their monthly savings?

Ans
✓ 1. ₹7000
✗ 2. ₹8000
✗ 3. ₹5000
✗ 4. ₹6000

Question ID : **239087861**
Status : **Answered**
Chosen Option : **1**

Q.8 The area of a rhombus is 300 cm^2. If the length of one of the diagonals of the rhombus is 30 cm, then what is the length (in cm) of the second diagonal?

Ans
✗ 1. 25
✗ 2. 10
✓ 3. 20
✗ 4. 30

Question ID : **239087870**

Status : **Answered**
Chosen Option : **2**

Q.9 If the height of an equilateral triangle is $20\sqrt{2}$cm, then what is its area (in cm^2)?

Ans

✗ 1. $\frac{800}{3}$

2. $\frac{1}{3}400\sqrt{3}$

3. $\frac{1}{3}800\sqrt{3}$

✗ 4. $\frac{400}{3}$

Question ID : **239087869**
Status : **Answered**
Chosen Option : **2**

Q.10 A number is first increased by 40% and then it is increased by 30%. What is the net percentage increase?

Ans

✓ 1. 82%

✗ 2. 96%

✗ 3. 72%

✗ 4. 70%

Question ID : **239087856**
Status : **Answered**
Chosen Option : **1**

Q.11 Ravika alone can complete three-fifth of a work in 105 days. Mallika can complete one-third of work in 50 days. In how many days Ravika and Mallika working together, can complete $\frac{26}{35}$ of the work?

Ans

1. 63 days

✗ 2. 70 days

✓ 3. 60 days

✗ 4. 80 days

Question ID : **239087865**
Status : **Answered**
Chosen Option : **3**

Q.12 The speed of a car is 36 km/h. How much time (in minutes) will a bus traveling at one-fifth of the speed of the car take to cover a distance of 900 m?

Ans

✗ 1. $5\frac{1}{2}$

2. $7\frac{1}{2}$

3. $10\frac{1}{2}$

4. $8\frac{1}{2}$

Question ID : **239087866**
Status : **Answered**
Chosen Option : **2**

Q.13

Ans
✗ 1. 1016
✗ 2. 1024
✓ 3. 1008
✗ 4. 1096

Question ID : **239087849**
Status : **Answered**
Chosen Option : **3**

Q.14 Average of 50 numbers was calculated as 20 when three numbers, 26, 36 and 64 were wrongly read as 31, 46 and 59 respectively. What is the correct average?

Ans
✗ 1. 26.2
✓ 2. 19.8
✗ 3. 20.2
✗ 4. 24.4

Question ID : **239087852**
Status : **Answered**
Chosen Option : **2**

Q.15

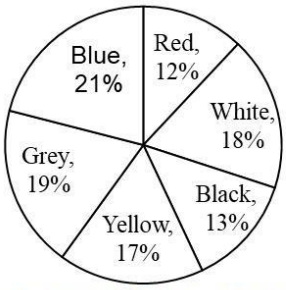

The Pie chart given below presents the percentages of the number of motor cycles of different colours out of the total number of motor cycles, parked in an area. The central angles shown in the Pie chart are not as per any chosen scale.

What is the central angle (nearest to one degree) corresponding to the motor cycles of black colour?

Ans
✗ 1. 44
✗ 2. 45
✗ 3. 46
✓ 4. 47

Question ID : **239087873**
Status : **Answered**
Chosen Option : **4**

Q.16 The data below shows the number of batsmen having different batting averages.

Average	Number of batsmen
40 – 44	12
44 – 48	10
48 – 52	8
52 – 56	6
56 – 60	4

What is the mean batting average per batsman?

Ans
✓ 1. 48
✗ 2. 47
✗ 3. 46
✗ 4. 45

Question ID : **239087855**
Status : **Answered**
Chosen Option : **1**

Q.17 Mohit is five times efficient as Rohit. If Mohit can complete a piece of work in 28 days less than Rohit, then in how many days can Rohit alone complete the same work?

Ans
1. 35 days
2. 32 days
3. 45 days
4. 40 days

Question ID : **239087864**
Status : **Answered**
Chosen Option : **1**

Q.18

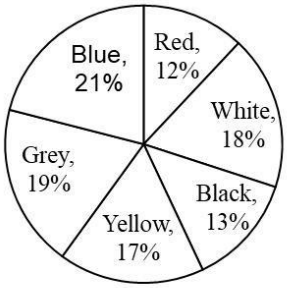

The Pie chart given below presents the percentages of the number of motor cycles of different colours out of the total number of motor cycles, parked in an area. The central angles shown in the Pie chart are not as per any chosen scale.

If the total number of motor cycles parked is 2300, then what is the number of red colour motor cycles out of them?

Ans
✗ 1. 284
✗ 2. 288
✗ 3. 280
✓ 4. 276

Question ID : **239087871**
Status : **Answered**
Chosen Option : **4**

Q.19 A sum of ₹2400 becomes ₹3600 in 6 years at a certain rate of compound interest (compounded annually). What will be the amount after 12 years at the same rate of interest?

Ans
✗ 1. ₹6000
✗ 2. ₹4800
✓ 3. ₹5400
✗ 4. ₹4500

Question ID : **239087863**
Status : **Answered**
Chosen Option : **3**

Q.20

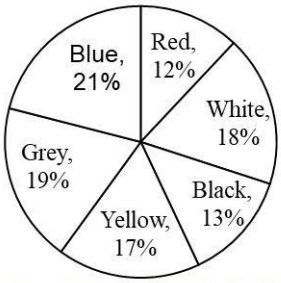

The Pie chart given below presents the percentages of the number of motor cycles of different colours out of the total number of motor cycles, parked in an area. The central angles shown in the Pie chart are not as per any chosen scale.

If the total number of motor cycles parked is 2300, the number having white colour is how much less than those having the blue colour?

Ans
✗ 1. 66
✗ 2. 72
✗ 3. 63
✓ 4. 69

Question ID : **239087872**
Status : **Answered**
Chosen Option : **4**

Q.21 A train, 700 m long crosses a pole in 35 seconds. How much time does it take to cross a platform of length 740 m?

Ans
✗ 1. 1 min 24 sec
✗ 2. 1 min 30 sec
✓ 3. 1 min 12 sec
✗ 4. 1 min 20 sec

Question ID : **239087867**
Status : **Answered**
Chosen Option : **3**

Q.22 If the selling price of an article is 25% of its cost price, then what will be the loss percentage?

Ans
✗ 1. 25%
✗ 2. 60%
✓ 3. 75%
✗ 4. 50%

Question ID : **239087857**
Status : **Answered**
Chosen Option : **3**

Q.23 A trader marked up his articles 25% more than the cost price. If he offered a discount of 10%, then what will be his profit percentage?

Ans
✗ 1. 10%
✓ 2. 12.5%
✗ 3. 25%
✗ 4. 37.5%

Question ID : **239087854**
Status : **Answered**
Chosen Option : **2**

Q.24 The ratio of the ages of two persons is 3 : 4. If the age of one of them is greater than the other by 8 years, then what is the sum of their ages?

Ans
1.

✗ 2. 58 years

✗ 3. 60 years

✓ 4. 56 years

Question ID : **239087859**
Status : **Answered**
Chosen Option : **4**

Q.25 What is the value of $\frac{3}{4} \div \left(\frac{1}{2} + \frac{1}{16}\right) + \frac{2}{3} of \frac{4}{9} \div \left(\frac{1}{3} - \frac{11}{81}\right) + \frac{1}{4} \times \frac{2}{3}$?

Ans

✓ 1. 3

✗ 2. 1

✗ 3. 2

✗ 4. 4

Question ID : **239087850**
Status : **Answered**
Chosen Option : **1**

Section : **General awareness**

Q.1 'Dhansiri' is the tributary of which of the following river?

Ans

✗ 1. Ganga

✗ 2. Narmada

✓ 3. Brahmaputra

✗ 4. Indus

Question ID : **239087618**
Status : **Not Answered**
Chosen Option : **--**

Q.2 'Kajri' folk song is related to which of the following state?

Ans

✗ 1. Maharashtra

✓ 2. Uttar Pradesh

✗ 3. Himachal Pradesh

✗ 4. Rajasthan

Question ID : **239087600**
Status : **Answered**
Chosen Option : **4**

Q.3 'Rani ki vav' motif is present on which of the following currency notes?

Ans

✗ 1. 50 Rupee Note

✗ 2. 200 Rupee Note

✗ 3. 10 Rupee Note

✓ 4. 100 Rupee Note

Question ID : **239087609**
Status : **Answered**
Chosen Option : **4**

Q.4
Who has been appointed as the Managing Director and Chief Financial Officer of World Bank in July 2019?

Ans
1. P.S.Jaykumar
2. Anshula Kant
3. Ravneet Gill
4. Amitabh Chaudhry

Question ID : **239087604**
Status : **Answered**
Chosen Option : **2**

Q.5 Which of the following Articles is related to Jammu & Kashmir state of India?

Ans
1. Article 378
2. Article 374
3. Article 370
4. Article 366

Question ID : **239087612**
Status : **Answered**
Chosen Option : **3**

Q.6 According to the Census 2011,what is the literacy rate of India?

Ans
1. 0.7404
2. 0.9401
3. 0.644
4. 0.8402

Question ID : **239087607**
Status : **Not Answered**
Chosen Option : **--**

Q.7 Which of the following ions are responsible for hardness ofwater?

Ans
1. Sodium and Magnesium ions
2. Calcium and Magnesium ions
3. Potassium and Calcium ions
4. Sodium and Calcium ions

Question ID : **239087615**
Status : **Answered**
Chosen Option : **4**

Q.8 When was the first amendment made to the Indian Constitution?

Ans
1. 1954
2. 1951
3. 1953
4. 1952

Question ID : **239087611**
Status : **Answered**
Chosen Option : **4**

Q.9 In which of the following state of India the only floating park in the world is situated?

Ans
1. Meghalaya
2. Manipur
3. Tripura

✗ 4. Assam

Question ID : **239087620**
Status : **Not Answered**
Chosen Option : **--**

Q.10 When did the Non-Cooperation Movement end?

Ans
✗ 1. 1930
✗ 2. 1925
✓ 3. 1922
✗ 4. 1920

Question ID : **239087622**
Status : **Answered**
Chosen Option : **1**

Q.11 Which of the following is the traditional theatre of Jammu and Kashmir?

Ans
✗ 1. Jatra
✗ 2. Swaang
✗ 3. Maach
✓ 4. Bhand Pather

Question ID : **239087599**
Status : **Not Answered**
Chosen Option : **--**

Q.12 The concept of 'The Four Noble Truths' belongs to which of the following religions?

Ans
✗ 1. Jainism
✗ 2. Sikhism
✗ 3. Hinduism
✓ 4. Buddhism

Question ID : **239087623**
Status : **Answered**
Chosen Option : **4**

Q.13 Who among the following received Rajiv Gandhi Khel Ratna Award 2018 in weightlifting?

Ans
✓ 1. Mirabai Chanu
✗ 2. Karnam Malleswari
✗ 3. Swati Singh
✗ 4. Sanjita Chanu

Question ID : **239087603**
Status : **Answered**
Chosen Option : **1**

Q.14 Who among the following has the power to promulgate ordinance?

Ans
✗ 1. Prime Minister
✓ 2. President
✗ 3. Chief Justice of Supreme Court
✗ 4. Defence Minister

Question ID : **239087610**

Status : **Answered**
Chosen Option : **2**

Q.15 Who is the inventor of Dynamite?

Ans
✔ 1. Alfred Nobel
✘ 2. Marie Currie
✘ 3. Robert Oppenheimer
✘ 4. Otto Hahn

Question ID : **239087613**
Status : **Answered**
Chosen Option : **1**

Q.16 'Equus caballus' is the scientific name of which of the following animals?

Ans
✘ 1. Cheeta
✔ 2. Horse
✘ 3. Wild Ass
✘ 4. Zebra

Question ID : **239087614**
Status : **Answered**
Chosen Option : **4**

Q.17 As of June 2019, who is the CEO of Central Bank of India?

Ans
✘ 1. P. V. Bharti
✘ 2. Shyam Srinivasan
✔ 3. Pallav Mohapatra
✘ 4. T. N. Manoharan

Question ID : **239087608**
Status : **Not Answered**
Chosen Option : **--**

Q.18 Which of the following award is given to a University for its all-round good performance in sports?

Ans
✔ 1. Maulana Abul Kalam Azad Trophy
✘ 2. Dhyanchand Award
✘ 3. Arjuna Award
✘ 4. Dronacharya Award

Question ID : **239087606**
Status : **Answered**
Chosen Option : **1**

Q.19 Which of the following Vitamin is related to Osteoporosis?

Ans
✘ 1. Vitamin B
✘ 2. Vitamin A
✘ 3. Vitamin C
✔ 4. Vitamin D

Question ID : **239087616**
Status : **Answered**
Chosen Option : **3**

Q.20 Who was the Mughal emperor during the 1857 revolt in India?

Ans
✗ 1. Shah Alam II
✗ 2. Alamgir II
✓ 3. Bahadur Shah II
✗ 4. Akbar Shah II

Question ID : **239087621**
Status : **Not Answered**
Chosen Option : **--**

Q.21 In which union territory of India, Bastille Day is celebrated?

Ans
✗ 1. Lakshadweep
✗ 2. Daman & Diu
✗ 3. Dadra and Nagar Haveli
✓ 4. Puducherry

Question ID : **239087601**
Status : **Answered**
Chosen Option : **1**

Q.22 Which of the following is a Communicable disease?

Ans
✓ 1. Measles
✗ 2. Asthma
✗ 3. Diabetes
✗ 4. Alzheimer

Question ID : **239087617**
Status : **Answered**
Chosen Option : **1**

Q.23 Who is the writer of the book 'Thoughts on Pakistan'?

Ans
✗ 1. Muhammad Ali Jinnah
✓ 2. Dr. B.R. Ambedkar
✗ 3. Mahatma Gandhi
✗ 4. Rajendra Prasad

Question ID : **239087605**
Status : **Answered**
Chosen Option : **1**

Q.24 Dipa Karmakar is associated with which of the following sports?

Ans
✗ 1. Golf
✓ 2. Gymnastics
✗ 3. Tennis
✗ 4. Badminton

Question ID : **239087602**
Status : **Answered**
Chosen Option : **2**

Q.25 Which of the following state of India is main producer of Chromite?

Ans
✗ 1. Goa
✓ 2. Odisha

3. Haryana

4. Rajasthan

Question ID : **239087619**
Status : **Answered**
Chosen Option : **2**

pdfinbox.in